Word Addition and Subtraction (within 100)

Name:

Solve each problem.

1) Olivia had ninety-five pieces of candy. Her friend gave her three more pieces. How many pieces of candy did Olivia have total?

2) A grocery store had sixty-three bottles of regular soda and two bottles of diet soda. How many bottles did they have total?

3) At the arcade Roger had won fifty-nine tickets. Later he won forty more tickets. How many tickets did Roger have total?

4) Tiffany had nine books. If she bought twenty-seven more at a yard sale how many would she have total?

5) Victor had seventy-four dollars saved up. After doing some chores his mother gave him another nineteen dollars. How much money does he have total?

6) A farmer planted twelve seeds on Wednesday and another twelve seeds on Thursday. How many seeds did he plant total?

7) A fast food restaurant sold fifty-six small hotdogs and twenty-two large hotdogs. How many hotdogs did they sell total?

8) Rachel had ninety-five sheets of paper in her desk and four more in her backpack. How many did she have total?

9) At the fair Faye started with seventy-one tickets and then bought fifteen more. How many tickets did Faye have total?

10) George had $87. Later he sold some of his old toys and got another $4. How much money does he have total?

11) In the first half of a trivia game Jerry scored twenty-five points. In the second half he scored fourteen points. How many points did he score total?

12) A baker already had twenty-eight cakes but made twelve extra. How many cakes did the baker have total?

Answers

1. _____
2. _____
3. _____
4. _____
5. _____
6. _____
7. _____
8. _____
9. _____
10. _____
11. _____
12. _____

1-10	92	83	75	67	58	50	42	33	25	17
11-12	8	0								

Word Addition and Subtraction (within 100) Name: **Answer Key**

Solve each problem.

1) Olivia had ninety-five pieces of candy. Her friend gave her three more pieces. How many pieces of candy did Olivia have total? — Add To (Result Unknown)

2) A grocery store had sixty-three bottles of regular soda and two bottles of diet soda. How many bottles did they have total? — Add To (Result Unknown)

3) At the arcade Roger had won fifty-nine tickets. Later he won forty more tickets. How many tickets did Roger have total? — Add To (Result Unknown)

4) Tiffany had nine books. If she bought twenty-seven more at a yard sale how many would she have total? — Add To (Result Unknown)

5) Victor had seventy-four dollars saved up. After doing some chores his mother gave him another nineteen dollars. How much money does he have total? — Add To (Result Unknown)

6) A farmer planted twelve seeds on Wednesday and another twelve seeds on Thursday. How many seeds did he plant total? — Add To (Result Unknown)

7) A fast food restaurant sold fifty-six small hotdogs and twenty-two large hotdogs. How many hotdogs did they sell total? — Add To (Result Unknown)

8) Rachel had ninety-five sheets of paper in her desk and four more in her backpack. How many did she have total? — Add To (Result Unknown)

9) At the fair Faye started with seventy-one tickets and then bought fifteen more. How many tickets did Faye have total? — Add To (Result Unknown)

10) George had $87. Later he sold some of his old toys and got another $4. How much money does he have total? — Add To (Result Unknown)

11) In the first half of a trivia game Jerry scored twenty-five points. In the second half he scored fourteen points. How many points did he score total? — Add To (Result Unknown)

12) A baker already had twenty-eight cakes but made twelve extra. How many cakes did the baker have total? — Add To (Result Unknown)

Answers

1. 98
2. 65
3. 99
4. 36
5. 93
6. 24
7. 78
8. 99
9. 86
10. 91
11. 39
12. 40

1-10	92	83	75	67	58	50	42	33	25	17
11-12	8	0								

Word Addition and Subtraction (within 100)

Name:

Solve each problem.

24	98	99	93	65
86	78	99	91	36

1) Olivia had ninety-five pieces of candy. Her friend gave her three more pieces. How many pieces of candy did Olivia have total?

2) A grocery store had sixty-three bottles of regular soda and two bottles of diet soda. How many bottles did they have total?

3) At the arcade Roger had won fifty-nine tickets. Later he won forty more tickets. How many tickets did Roger have total?

4) Tiffany had nine books. If she bought twenty-seven more at a yard sale how many would she have total?

5) Victor had seventy-four dollars saved up. After doing some chores his mother gave him another nineteen dollars. How much money does he have total?

6) A farmer planted twelve seeds on Wednesday and another twelve seeds on Thursday. How many seeds did he plant total?

7) A fast food restaurant sold fifty-six small hotdogs and twenty-two large hotdogs. How many hotdogs did they sell total?

8) Rachel had ninety-five sheets of paper in her desk and four more in her backpack. How many did she have total?

9) At the fair Faye started with seventy-one tickets and then bought fifteen more. How many tickets did Faye have total?

10) George had $87. Later he sold some of his old toys and got another $4. How much money does he have total?

Answers

1. _____
2. _____
3. _____
4. _____
5. _____
6. _____
7. _____
8. _____
9. _____
10. _____

1-10	90	80	70	60	50	40	30	20	10	0

Word Addition and Subtraction (within 100)

Name:

Solve each problem.

1) For a party Henry spent seventeen dollars on food and five dollars on drinks. How much did Henry spend total?

2) A store has twenty-six shirts. Later they got in eleven more shirts. How many shirts does the store have now?

3) Emily spent fifty-two minutes drawing at school and twenty-two minutes drawing at home. How many minutes total did she spend drawing?

4) Billy owned thirty-nine baseball cards. For his birthday he got thirty-six more. How many cards does Billy have total?

5) A farmer planted seventy-eight seeds on Wednesday and another ten seeds on Thursday. How many seeds did he plant total?

6) A baker already had thirty cakes but made twenty extra. How many cakes did the baker have total?

7) At the zoo Robin took seventy-nine pictures. If her sister took another nine pictures, how many did they take total?

8) In the first half of a trivia game Dave scored ninety-three points. In the second half he scored three points. How many points did he score total?

9) Edward had ninety-two dollars saved up. After doing some chores his mother gave him another six dollars. How much money does he have total?

10) There were sixty people in line at lunch when sixteen more got in line. How many people were there total in line?

11) A store sold eighty-three cold drinks and two hot drinks. How many drinks did they sell total?

12) A pet store had thirty kittens. If they got another twenty-one kittens, how many would they have total?

Answers

1. _____
2. _____
3. _____
4. _____
5. _____
6. _____
7. _____
8. _____
9. _____
10. _____
11. _____
12. _____

1-10	92	83	75	67	58	50	42	33	25	17
11-12	8	0								

Word Addition and Subtraction (within 100) Name: **Answer Key**

Solve each problem.

1) For a party Henry spent seventeen dollars on food and five dollars on drinks. How much did Henry spend total? Add To (Result Unknown)

2) A store has twenty-six shirts. Later they got in eleven more shirts. How many shirts does the store have now? Add To (Result Unknown)

3) Emily spent fifty-two minutes drawing at school and twenty-two minutes drawing at home. How many minutes total did she spend drawing? Add To (Result Unknown)

4) Billy owned thirty-nine baseball cards. For his birthday he got thirty-six more. How many cards does Billy have total? Add To (Result Unknown)

5) A farmer planted seventy-eight seeds on Wednesday and another ten seeds on Thursday. How many seeds did he plant total? Add To (Result Unknown)

6) A baker already had thirty cakes but made twenty extra. How many cakes did the baker have total? Add To (Result Unknown)

7) At the zoo Robin took seventy-nine pictures. If her sister took another nine pictures, how many did they take total? Add To (Result Unknown)

8) In the first half of a trivia game Dave scored ninety-three points. In the second half he scored three points. How many points did he score total? Add To (Result Unknown)

9) Edward had ninety-two dollars saved up. After doing some chores his mother gave him another six dollars. How much money does he have total? Add To (Result Unknown)

10) There were sixty people in line at lunch when sixteen more got in line. How many people were there total in line? Add To (Result Unknown)

11) A store sold eighty-three cold drinks and two hot drinks. How many drinks did they sell total? Add To (Result Unknown)

12) A pet store had thirty kittens. If they got another twenty-one kittens, how many would they have total? Add To (Result Unknown)

Answers

1. 22
2. 37
3. 74
4. 75
5. 88
6. 50
7. 88
8. 96
9. 98
10. 76
11. 85
12. 51

1-10	92	83	75	67	58	50	42	33	25	17
11-12	8	0								

Word Addition and Subtraction (within 100)

Name:

Solve each problem.

88	74	98	37	22
88	76	50	96	75

1) For a party Henry spent seventeen dollars on food and five dollars on drinks. How much did Henry spend total?

2) A store has twenty-six shirts. Later they got in eleven more shirts. How many shirts does the store have now?

3) Emily spent fifty-two minutes drawing at school and twenty-two minutes drawing at home. How many minutes total did she spend drawing?

4) Billy owned thirty-nine baseball cards. For his birthday he got thirty-six more. How many cards does Billy have total?

5) A farmer planted seventy-eight seeds on Wednesday and another ten seeds on Thursday. How many seeds did he plant total?

6) A baker already had thirty cakes but made twenty extra. How many cakes did the baker have total?

7) At the zoo Robin took seventy-nine pictures. If her sister took another nine pictures, how many did they take total?

8) In the first half of a trivia game Dave scored ninety-three points. In the second half he scored three points. How many points did he score total?

9) Edward had ninety-two dollars saved up. After doing some chores his mother gave him another six dollars. How much money does he have total?

10) There were sixty people in line at lunch when sixteen more got in line. How many people were there total in line?

Answers

1. _____
2. _____
3. _____
4. _____
5. _____
6. _____
7. _____
8. _____
9. _____
10. _____

1-10	90	80	70	60	50	40	30	20	10	0

Word Addition and Subtraction (within 100)

Name:

Solve each problem.

1) A grocery store had seventy-three bottles of regular soda and thirteen bottles of diet soda. How many bottles did they have total?

2) Lana had eighteen books. If she bought sixty-two more at a yard sale how many would she have total?

3) For Halloween Mike got ninety ounces of candy and Emily got three ounces of candy. What is the combined weight they received?

4) Billy collected eighty-six cans to recycle on Monday and five more on Tuesday. How many cans did Billy collect all together?

5) A store sold ninety-three cold drinks and four hot drinks. How many drinks did they sell total?

6) For a party Will spent sixty dollars on food and sixteen dollars on drinks. How much did Will spend total?

7) At the zoo Robin took fifty-eight pictures. If her sister took another nine pictures, how many did they take total?

8) On Facebook Faye had fifty-two photos of her friends and sixteen photos of her family. How many photos did she have total?

9) A pet store had sixty-seven birds that talked and six that didn't. How many birds did the pet store have total?

10) A store has forty-one shirts. Later they got in fourteen more shirts. How many shirts does the store have now?

11) At the arcade Kaleb had won sixty-three tickets. Later he won thirty-one more tickets. How many tickets did Kaleb have total?

12) At the fair Haley started with sixty-six tickets and then bought two more. How many tickets did Haley have total?

Answers

1. _____
2. _____
3. _____
4. _____
5. _____
6. _____
7. _____
8. _____
9. _____
10. _____
11. _____
12. _____

1-10	92	83	75	67	58	50	42	33	25	17
11-12	8	0								

Word Addition and Subtraction (within 100) Name: **Answer Key**

Solve each problem.

1) A grocery store had seventy-three bottles of regular soda and thirteen bottles of diet soda. How many bottles did they have total? Add To (Result Unknown)

2) Lana had eighteen books. If she bought sixty-two more at a yard sale how many would she have total? Add To (Result Unknown)

3) For Halloween Mike got ninety ounces of candy and Emily got three ounces of candy. What is the combined weight they received? Add To (Result Unknown)

4) Billy collected eighty-six cans to recycle on Monday and five more on Tuesday. How many cans did Billy collect all together? Add To (Result Unknown)

5) A store sold ninety-three cold drinks and four hot drinks. How many drinks did they sell total? Add To (Result Unknown)

6) For a party Will spent sixty dollars on food and sixteen dollars on drinks. How much did Will spend total? Add To (Result Unknown)

7) At the zoo Robin took fifty-eight pictures. If her sister took another nine pictures, how many did they take total? Add To (Result Unknown)

8) On Facebook Faye had fifty-two photos of her friends and sixteen photos of her family. How many photos did she have total? Add To (Result Unknown)

9) A pet store had sixty-seven birds that talked and six that didn't. How many birds did the pet store have total? Add To (Result Unknown)

10) A store has forty-one shirts. Later they got in fourteen more shirts. How many shirts does the store have now? Add To (Result Unknown)

11) At the arcade Kaleb had won sixty-three tickets. Later he won thirty-one more tickets. How many tickets did Kaleb have total? Add To (Result Unknown)

12) At the fair Haley started with sixty-six tickets and then bought two more. How many tickets did Haley have total? Add To (Result Unknown)

Answers

1. **86**
2. **80**
3. **93**
4. **91**
5. **97**
6. **76**
7. **67**
8. **68**
9. **73**
10. **55**
11. **94**
12. **68**

1-10	92	83	75	67	58	50	42	33	25	17
11-12	8	0								

Word Addition and Subtraction (within 100)

Name:

Solve each problem.

73	76	67	97	91
86	55	80	93	68

1) A grocery store had seventy-three bottles of regular soda and thirteen bottles of diet soda. How many bottles did they have total?

2) Lana had eighteen books. If she bought sixty-two more at a yard sale how many would she have total?

3) For Halloween Mike got ninety ounces of candy and Emily got three ounces of candy. What is the combined weight they received?

4) Billy collected eighty-six cans to recycle on Monday and five more on Tuesday. How many cans did Billy collect all together?

5) A store sold ninety-three cold drinks and four hot drinks. How many drinks did they sell total?

6) For a party Will spent sixty dollars on food and sixteen dollars on drinks. How much did Will spend total?

7) At the zoo Robin took fifty-eight pictures. If her sister took another nine pictures, how many did they take total?

8) On Facebook Faye had fifty-two photos of her friends and sixteen photos of her family. How many photos did she have total?

9) A pet store had sixty-seven birds that talked and six that didn't. How many birds did the pet store have total?

10) A store has forty-one shirts. Later they got in fourteen more shirts. How many shirts does the store have now?

Answers

1. _____
2. _____
3. _____
4. _____
5. _____
6. _____
7. _____
8. _____
9. _____
10. _____

1-10	90	80	70	60	50	40	30	20	10	0

Word Addition and Subtraction (within 100)

Name:

Solve each problem.

1) A farmer planted fifty-seven seeds on Wednesday and another five seeds on Thursday. How many seeds did he plant total?

2) A restaurant sold forty-one sodas in the morning and four in the afternoon. How many sodas did they sell total?

3) Mike was playing basketball with his friend. Mike scored sixty-two points and his friend scored twenty-six points. How many points did they score total?

4) Billy collected fifty cans to recycle on Monday and forty-four more on Tuesday. How many cans did Billy collect all together?

5) For Halloween Adam got forty ounces of candy and Gwen got twenty ounces of candy. What is the combined weight they received?

6) An aquarium had thirty-six fish in it. Later they added thirty-four fish. How many fish are in the aquarium now?

7) At the fair Robin started with sixty-four tickets and then bought twenty-seven more. How many tickets did Robin have total?

8) For a party Dave spent seventy-eight dollars on food and fifteen dollars on drinks. How much did Dave spend total?

9) A store sold seventy-five cold drinks and twelve hot drinks. How many drinks did they sell total?

10) A grocery store had nineteen bottles of regular soda and six bottles of diet soda. How many bottles did they have total?

11) A pet store had fifty kittens. If they got another fifteen kittens, how many would they have total?

12) Haley spent sixty minutes drawing at school and thirty-five minutes drawing at home. How many minutes total did she spend drawing?

Answers

1. _____
2. _____
3. _____
4. _____
5. _____
6. _____
7. _____
8. _____
9. _____
10. _____
11. _____
12. _____

1-10	92	83	75	67	58	50	42	33	25	17
11-12	8	0								

Word Addition and Subtraction (within 100) Name: **Answer Key**

Solve each problem.

1) A farmer planted fifty-seven seeds on Wednesday and another five seeds on Thursday. How many seeds did he plant total? Add To (Result Unknown)

2) A restaurant sold forty-one sodas in the morning and four in the afternoon. How many sodas did they sell total? Add To (Result Unknown)

3) Mike was playing basketball with his friend. Mike scored sixty-two points and his friend scored twenty-six points. How many points did they score total? Add To (Result Unknown)

4) Billy collected fifty cans to recycle on Monday and forty-four more on Tuesday. How many cans did Billy collect all together? Add To (Result Unknown)

5) For Halloween Adam got forty ounces of candy and Gwen got twenty ounces of candy. What is the combined weight they received? Add To (Result Unknown)

6) An aquarium had thirty-six fish in it. Later they added thirty-four fish. How many fish are in the aquarium now? Add To (Result Unknown)

7) At the fair Robin started with sixty-four tickets and then bought twenty-seven more. How many tickets did Robin have total? Add To (Result Unknown)

8) For a party Dave spent seventy-eight dollars on food and fifteen dollars on drinks. How much did Dave spend total? Add To (Result Unknown)

9) A store sold seventy-five cold drinks and twelve hot drinks. How many drinks did they sell total? Add To (Result Unknown)

10) A grocery store had nineteen bottles of regular soda and six bottles of diet soda. How many bottles did they have total? Add To (Result Unknown)

11) A pet store had fifty kittens. If they got another fifteen kittens, how many would they have total? Add To (Result Unknown)

12) Haley spent sixty minutes drawing at school and thirty-five minutes drawing at home. How many minutes total did she spend drawing? Add To (Result Unknown)

Answers

1. **62**
2. **45**
3. **88**
4. **94**
5. **60**
6. **70**
7. **91**
8. **93**
9. **87**
10. **25**
11. **65**
12. **95**

1-10	92	83	75	67	58	50	42	33	25	17
11-12	8	0								

Word Addition and Subtraction (within 100)

Name:

Solve each problem.

45	93	70	87	91
88	60	25	94	62

1) A farmer planted fifty-seven seeds on Wednesday and another five seeds on Thursday. How many seeds did he plant total?

2) A restaurant sold forty-one sodas in the morning and four in the afternoon. How many sodas did they sell total?

3) Mike was playing basketball with his friend. Mike scored sixty-two points and his friend scored twenty-six points. How many points did they score total?

4) Billy collected fifty cans to recycle on Monday and forty-four more on Tuesday. How many cans did Billy collect all together?

5) For Halloween Adam got forty ounces of candy and Gwen got twenty ounces of candy. What is the combined weight they received?

6) An aquarium had thirty-six fish in it. Later they added thirty-four fish. How many fish are in the aquarium now?

7) At the fair Robin started with sixty-four tickets and then bought twenty-seven more. How many tickets did Robin have total?

8) For a party Dave spent seventy-eight dollars on food and fifteen dollars on drinks. How much did Dave spend total?

9) A store sold seventy-five cold drinks and twelve hot drinks. How many drinks did they sell total?

10) A grocery store had nineteen bottles of regular soda and six bottles of diet soda. How many bottles did they have total?

Answers

1. _____
2. _____
3. _____
4. _____
5. _____
6. _____
7. _____
8. _____
9. _____
10. _____

1-10	90	80	70	60	50	40	30	20	10	0

Word Addition and Subtraction (within 100)

Name:

Solve each problem.

1) While exercising Henry did fifty-seven push-ups in the morning and twenty-one more in the afternoon. How many push-ups did Henry do total?

2) A store sold thirty-seven cold drinks and twenty hot drinks. How many drinks did they sell total?

3) For Halloween Mike got fifty-four ounces of candy and Emily got seven ounces of candy. What is the combined weight they received?

4) Carol had forty-five sheets of paper in her desk and thirteen more in her backpack. How many did she have total?

5) At the zoo Gwen took eighty-eight pictures. If her sister took another six pictures, how many did they take total?

6) Nancy had eighty-nine DS games and her friend had two games. How many do they have total?

7) Oliver collected fifty-three cans to recycle on Monday and two more on Tuesday. How many cans did Oliver collect all together?

8) While playing a game Dave had forty-nine points. If he scored another forty-seven points, how many points would he have total?

9) In the first half of a trivia game Edward scored forty-eight points. In the second half he scored seven points. How many points did he score total?

10) A pet store had seventy-one kittens. If they got another twenty-two kittens, how many would they have total?

11) For a party Kaleb spent seventy-five dollars on food and two dollars on drinks. How much did Kaleb spend total?

12) On Facebook Haley had seventy-one photos of her friends and twenty-eight photos of her family. How many photos did she have total?

Answers

1. _____
2. _____
3. _____
4. _____
5. _____
6. _____
7. _____
8. _____
9. _____
10. _____
11. _____
12. _____

1-10	92	83	75	67	58	50	42	33	25	17
11-12	8	0								

Word Addition and Subtraction (within 100) Name: **Answer Key**

Solve each problem.

1) While exercising Henry did fifty-seven push-ups in the morning and twenty-one more in the afternoon. How many push-ups did Henry do total? Add To (Result Unknown)

2) A store sold thirty-seven cold drinks and twenty hot drinks. How many drinks did they sell total? Add To (Result Unknown)

3) For Halloween Mike got fifty-four ounces of candy and Emily got seven ounces of candy. What is the combined weight they received? Add To (Result Unknown)

4) Carol had forty-five sheets of paper in her desk and thirteen more in her backpack. How many did she have total? Add To (Result Unknown)

5) At the zoo Gwen took eighty-eight pictures. If her sister took another six pictures, how many did they take total? Add To (Result Unknown)

6) Nancy had eighty-nine DS games and her friend had two games. How many do they have total? Add To (Result Unknown)

7) Oliver collected fifty-three cans to recycle on Monday and two more on Tuesday. How many cans did Oliver collect all together? Add To (Result Unknown)

8) While playing a game Dave had forty-nine points. If he scored another forty-seven points, how many points would he have total? Add To (Result Unknown)

9) In the first half of a trivia game Edward scored forty-eight points. In the second half he scored seven points. How many points did he score total? Add To (Result Unknown)

10) A pet store had seventy-one kittens. If they got another twenty-two kittens, how many would they have total? Add To (Result Unknown)

11) For a party Kaleb spent seventy-five dollars on food and two dollars on drinks. How much did Kaleb spend total? Add To (Result Unknown)

12) On Facebook Haley had seventy-one photos of her friends and twenty-eight photos of her family. How many photos did she have total? Add To (Result Unknown)

Answers

1. 78
2. 57
3. 61
4. 58
5. 94
6. 91
7. 55
8. 96
9. 55
10. 93
11. 77
12. 99

1-10	92	83	75	67	58	50	42	33	25	17
11-12	8	0								

Word Addition and Subtraction (within 100) Name:

Solve each problem.

91	78	55	61	58
55	94	57	96	93

1) While exercising Henry did fifty-seven push-ups in the morning and twenty-one more in the afternoon. How many push-ups did Henry do total?

2) A store sold thirty-seven cold drinks and twenty hot drinks. How many drinks did they sell total?

3) For Halloween Mike got fifty-four ounces of candy and Emily got seven ounces of candy. What is the combined weight they received?

4) Carol had forty-five sheets of paper in her desk and thirteen more in her backpack. How many did she have total?

5) At the zoo Gwen took eighty-eight pictures. If her sister took another six pictures, how many did they take total?

6) Nancy had eighty-nine DS games and her friend had two games. How many do they have total?

7) Oliver collected fifty-three cans to recycle on Monday and two more on Tuesday. How many cans did Oliver collect all together?

8) While playing a game Dave had forty-nine points. If he scored another forty-seven points, how many points would he have total?

9) In the first half of a trivia game Edward scored forty-eight points. In the second half he scored seven points. How many points did he score total?

10) A pet store had seventy-one kittens. If they got another twenty-two kittens, how many would they have total?

Answers

1. _____
2. _____
3. _____
4. _____
5. _____
6. _____
7. _____
8. _____
9. _____
10. _____

1-10	90	80	70	60	50	40	30	20	10	0

Word Addition and Subtraction (within 100)

Name:

Solve each problem.

1) Janet picked up eighty-four pieces of paper from the floor. If Henry picked up two pieces, how many did they pick up total?

2) A store sold fifty-three cold drinks and forty-six hot drinks. How many drinks did they sell total?

3) A fast food restaurant sold fifty-five small hotdogs and eighteen large hotdogs. How many hotdogs did they sell total?

4) Carol had forty-seven DS games and her friend had forty-seven games. How many do they have total?

5) A grocery store had eighty-eight bottles of regular soda and eleven bottles of diet soda. How many bottles did they have total?

6) Nancy spent seventy-eight minutes drawing at school and five minutes drawing at home. How many minutes total did she spend drawing?

7) Robin went to the movies seventy-nine times last year and nine times this year. How many times did Robin go to the movies total?

8) An aquarium had thirteen fish in it. Later they added six fish. How many fish are in the aquarium now?

9) A farmer planted sixty-nine seeds on Wednesday and another four seeds on Thursday. How many seeds did he plant total?

10) While playing a game Roger had forty-five points. If he scored another thirteen points, how many points would he have total?

11) At the arcade Kaleb had won eighty-seven tickets. Later he won eight more tickets. How many tickets did Kaleb have total?

12) A clown gave away ninety-one balloons to girls and three balloons to boys. How many balloons did he give away total?

Answers

1. _____
2. _____
3. _____
4. _____
5. _____
6. _____
7. _____
8. _____
9. _____
10. _____
11. _____
12. _____

1-10	92	83	75	67	58	50	42	33	25	17
11-12	8	0								

Word Addition and Subtraction (within 100) Name: **Answer Key**

Solve each problem.

1) Janet picked up eighty-four pieces of paper from the floor. If Henry picked up two pieces, how many did they pick up total? Add To (Result Unknown)

2) A store sold fifty-three cold drinks and forty-six hot drinks. How many drinks did they sell total? Add To (Result Unknown)

3) A fast food restaurant sold fifty-five small hotdogs and eighteen large hotdogs. How many hotdogs did they sell total? Add To (Result Unknown)

4) Carol had forty-seven DS games and her friend had forty-seven games. How many do they have total? Add To (Result Unknown)

5) A grocery store had eighty-eight bottles of regular soda and eleven bottles of diet soda. How many bottles did they have total? Add To (Result Unknown)

6) Nancy spent seventy-eight minutes drawing at school and five minutes drawing at home. How many minutes total did she spend drawing? Add To (Result Unknown)

7) Robin went to the movies seventy-nine times last year and nine times this year. How many times did Robin go to the movies total? Add To (Result Unknown)

8) An aquarium had thirteen fish in it. Later they added six fish. How many fish are in the aquarium now? Add To (Result Unknown)

9) A farmer planted sixty-nine seeds on Wednesday and another four seeds on Thursday. How many seeds did he plant total? Add To (Result Unknown)

10) While playing a game Roger had forty-five points. If he scored another thirteen points, how many points would he have total? Add To (Result Unknown)

11) At the arcade Kaleb had won eighty-seven tickets. Later he won eight more tickets. How many tickets did Kaleb have total? Add To (Result Unknown)

12) A clown gave away ninety-one balloons to girls and three balloons to boys. How many balloons did he give away total? Add To (Result Unknown)

Answers

1. **86**
2. **99**
3. **73**
4. **94**
5. **99**
6. **83**
7. **88**
8. **19**
9. **73**
10. **58**
11. **95**
12. **94**

1-10	92	83	75	67	58	50	42	33	25	17
11-12	8	0								

Word Addition and Subtraction (within 100) Name:

Solve each problem.

58	99	83	19	73
88	86	94	99	73

1) Janet picked up eighty-four pieces of paper from the floor. If Henry picked up two pieces, how many did they pick up total?

2) A store sold fifty-three cold drinks and forty-six hot drinks. How many drinks did they sell total?

3) A fast food restaurant sold fifty-five small hotdogs and eighteen large hotdogs. How many hotdogs did they sell total?

4) Carol had forty-seven DS games and her friend had forty-seven games. How many do they have total?

5) A grocery store had eighty-eight bottles of regular soda and eleven bottles of diet soda. How many bottles did they have total?

6) Nancy spent seventy-eight minutes drawing at school and five minutes drawing at home. How many minutes total did she spend drawing?

7) Robin went to the movies seventy-nine times last year and nine times this year. How many times did Robin go to the movies total?

8) An aquarium had thirteen fish in it. Later they added six fish. How many fish are in the aquarium now?

9) A farmer planted sixty-nine seeds on Wednesday and another four seeds on Thursday. How many seeds did he plant total?

10) While playing a game Roger had forty-five points. If he scored another thirteen points, how many points would he have total?

Answers

1. _____
2. _____
3. _____
4. _____
5. _____
6. _____
7. _____
8. _____
9. _____
10. _____

1-10	90	80	70	60	50	40	30	20	10	0

Word Addition and Subtraction (within 100)

Name:

Solve each problem.

1) Henry owned sixty-four baseball cards. For his birthday he got sixteen more. How many cards does Henry have total?

2) At the zoo Lana took twenty-six pictures. If her sister took another ten pictures, how many did they take total?

3) Mike had $95. Later he sold some of his old toys and got another $2. How much money does he have total?

4) A pet store had thirty-one kittens. If they got another twenty-four kittens, how many would they have total?

5) A fast food restaurant sold forty-four small hotdogs and thirty-three large hotdogs. How many hotdogs did they sell total?

6) On Facebook Nancy had fifty-six photos of her friends and forty-three photos of her family. How many photos did she have total?

7) In the first half of a trivia game Oliver scored sixty-two points. In the second half he scored eight points. How many points did he score total?

8) While exercising Dave did fifty-six push-ups in the morning and eighteen more in the afternoon. How many push-ups did Dave do total?

9) A store has forty-nine shirts. Later they got in twenty-six more shirts. How many shirts does the store have now?

10) Olivia spent forty-five minutes drawing at school and eight minutes drawing at home. How many minutes total did she spend drawing?

11) A baker already had ninety cakes but made nine extra. How many cakes did the baker have total?

12) At the arcade Tom had won sixty-five tickets. Later he won nineteen more tickets. How many tickets did Tom have total?

Answers

1. _____
2. _____
3. _____
4. _____
5. _____
6. _____
7. _____
8. _____
9. _____
10. _____
11. _____
12. _____

1-10	92	83	75	67	58	50	42	33	25	17
11-12	8	0								

Word Addition and Subtraction (within 100) Name: **Answer Key**

Solve each problem.

1) Henry owned sixty-four baseball cards. For his birthday he got sixteen more. How many cards does Henry have total? Add To (Result Unknown)

2) At the zoo Lana took twenty-six pictures. If her sister took another ten pictures, how many did they take total? Add To (Result Unknown)

3) Mike had $95. Later he sold some of his old toys and got another $2. How much money does he have total? Add To (Result Unknown)

4) A pet store had thirty-one kittens. If they got another twenty-four kittens, how many would they have total? Add To (Result Unknown)

5) A fast food restaurant sold forty-four small hotdogs and thirty-three large hotdogs. How many hotdogs did they sell total? Add To (Result Unknown)

6) On Facebook Nancy had fifty-six photos of her friends and forty-three photos of her family. How many photos did she have total? Add To (Result Unknown)

7) In the first half of a trivia game Oliver scored sixty-two points. In the second half he scored eight points. How many points did he score total? Add To (Result Unknown)

8) While exercising Dave did fifty-six push-ups in the morning and eighteen more in the afternoon. How many push-ups did Dave do total? Add To (Result Unknown)

9) A store has forty-nine shirts. Later they got in twenty-six more shirts. How many shirts does the store have now? Add To (Result Unknown)

10) Olivia spent forty-five minutes drawing at school and eight minutes drawing at home. How many minutes total did she spend drawing? Add To (Result Unknown)

11) A baker already had ninety cakes but made nine extra. How many cakes did the baker have total? Add To (Result Unknown)

12) At the arcade Tom had won sixty-five tickets. Later he won nineteen more tickets. How many tickets did Tom have total? Add To (Result Unknown)

Answers

1. **80**
2. **36**
3. **97**
4. **55**
5. **77**
6. **99**
7. **70**
8. **74**
9. **75**
10. **53**
11. **99**
12. **84**

1-10	92	83	75	67	58	50	42	33	25	17
11-12	8	0								

Word Addition and Subtraction (within 100)

Name:

Solve each problem.

74	80	70	36	97
77	99	53	75	55

1) Henry owned sixty-four baseball cards. For his birthday he got sixteen more. How many cards does Henry have total?

2) At the zoo Lana took twenty-six pictures. If her sister took another ten pictures, how many did they take total?

3) Mike had $95. Later he sold some of his old toys and got another $2. How much money does he have total?

4) A pet store had thirty-one kittens. If they got another twenty-four kittens, how many would they have total?

5) A fast food restaurant sold forty-four small hotdogs and thirty-three large hotdogs. How many hotdogs did they sell total?

6) On Facebook Nancy had fifty-six photos of her friends and forty-three photos of her family. How many photos did she have total?

7) In the first half of a trivia game Oliver scored sixty-two points. In the second half he scored eight points. How many points did he score total?

8) While exercising Dave did fifty-six push-ups in the morning and eighteen more in the afternoon. How many push-ups did Dave do total?

9) A store has forty-nine shirts. Later they got in twenty-six more shirts. How many shirts does the store have now?

10) Olivia spent forty-five minutes drawing at school and eight minutes drawing at home. How many minutes total did she spend drawing?

Answers

1. _____
2. _____
3. _____
4. _____
5. _____
6. _____
7. _____
8. _____
9. _____
10. _____

Word Addition and Subtraction (within 100)

Name:

Solve each problem.

1) A grocery store had ninety-three bottles of regular soda and six bottles of diet soda. How many bottles did they have total?

2) At the zoo Lana took seventy-five pictures. If her sister took another sixteen pictures, how many did they take total?

3) Emily received ninety-four text messages before noon and another three after noon. How many text messages did Emily receive total?

4) Carol had sixty-eight pieces of candy. Her friend gave her twenty-five more pieces. How many pieces of candy did Carol have total?

5) At the fair Gwen started with seventy-one tickets and then bought four more. How many tickets did Gwen have total?

6) An aquarium had seven fish in it. Later they added two fish. How many fish are in the aquarium now?

7) At the arcade Oliver had won forty-five tickets. Later he won twelve more tickets. How many tickets did Oliver have total?

8) Faye had ninety-two sheets of paper in her desk and five more in her backpack. How many did she have total?

9) A clown gave away forty-nine balloons to girls and four balloons to boys. How many balloons did he give away total?

10) A farmer planted eighty-one seeds on Wednesday and another fourteen seeds on Thursday. How many seeds did he plant total?

11) Maria picked up thirty-two pieces of paper from the floor. If Kaleb picked up twelve pieces, how many did they pick up total?

12) A baker already had eighty cakes but made two extra. How many cakes did the baker have total?

Answers

1. _____
2. _____
3. _____
4. _____
5. _____
6. _____
7. _____
8. _____
9. _____
10. _____
11. _____
12. _____

1-10	92	83	75	67	58	50	42	33	25	17
11-12	8	0								

Word Addition and Subtraction (within 100) Name: **Answer Key**

Solve each problem.

1) A grocery store had ninety-three bottles of regular soda and six bottles of diet soda. How many bottles did they have total? Add To (Result Unknown)

2) At the zoo Lana took seventy-five pictures. If her sister took another sixteen pictures, how many did they take total? Add To (Result Unknown)

3) Emily received ninety-four text messages before noon and another three after noon. How many text messages did Emily receive total? Add To (Result Unknown)

4) Carol had sixty-eight pieces of candy. Her friend gave her twenty-five more pieces. How many pieces of candy did Carol have total? Add To (Result Unknown)

5) At the fair Gwen started with seventy-one tickets and then bought four more. How many tickets did Gwen have total? Add To (Result Unknown)

6) An aquarium had seven fish in it. Later they added two fish. How many fish are in the aquarium now? Add To (Result Unknown)

7) At the arcade Oliver had won forty-five tickets. Later he won twelve more tickets. How many tickets did Oliver have total? Add To (Result Unknown)

8) Faye had ninety-two sheets of paper in her desk and five more in her backpack. How many did she have total? Add To (Result Unknown)

9) A clown gave away forty-nine balloons to girls and four balloons to boys. How many balloons did he give away total? Add To (Result Unknown)

10) A farmer planted eighty-one seeds on Wednesday and another fourteen seeds on Thursday. How many seeds did he plant total? Add To (Result Unknown)

11) Maria picked up thirty-two pieces of paper from the floor. If Kaleb picked up twelve pieces, how many did they pick up total? Add To (Result Unknown)

12) A baker already had eighty cakes but made two extra. How many cakes did the baker have total? Add To (Result Unknown)

Answers

1. **99**
2. **91**
3. **97**
4. **93**
5. **75**
6. **9**
7. **57**
8. **97**
9. **53**
10. **95**
11. **44**
12. **82**

1-10	92	83	75	67	58	50	42	33	25	17
11-12	8	0								

Word Addition and Subtraction (within 100) Name:

Solve each problem.

93	91	99	9	57
75	53	95	97	97

1) A grocery store had ninety-three bottles of regular soda and six bottles of diet soda. How many bottles did they have total?

2) At the zoo Lana took seventy-five pictures. If her sister took another sixteen pictures, how many did they take total?

3) Emily received ninety-four text messages before noon and another three after noon. How many text messages did Emily receive total?

4) Carol had sixty-eight pieces of candy. Her friend gave her twenty-five more pieces. How many pieces of candy did Carol have total?

5) At the fair Gwen started with seventy-one tickets and then bought four more. How many tickets did Gwen have total?

6) An aquarium had seven fish in it. Later they added two fish. How many fish are in the aquarium now?

7) At the arcade Oliver had won forty-five tickets. Later he won twelve more tickets. How many tickets did Oliver have total?

8) Faye had ninety-two sheets of paper in her desk and five more in her backpack. How many did she have total?

9) A clown gave away forty-nine balloons to girls and four balloons to boys. How many balloons did he give away total?

10) A farmer planted eighty-one seeds on Wednesday and another fourteen seeds on Thursday. How many seeds did he plant total?

Answers

1. _____
2. _____
3. _____
4. _____
5. _____
6. _____
7. _____
8. _____
9. _____
10. _____

1-10	90	80	70	60	50	40	30	20	10	0

Word Addition and Subtraction (within 100)

Name:

Solve each problem.

1) Henry collected seventy-three cans to recycle on Monday and seven more on Tuesday. How many cans did Henry collect all together?

2) A pet store had seventy-three birds that talked and four that didn't. How many birds did the pet store have total?

3) Emily received fifty-three text messages before noon and another four after noon. How many text messages did Emily receive total?

4) At the zoo Carol took fifty-seven pictures. If her sister took another ten pictures, how many did they take total?

5) Gwen spent forty-nine minutes drawing at school and two minutes drawing at home. How many minutes total did she spend drawing?

6) A clown gave away twenty-eight balloons to girls and seventeen balloons to boys. How many balloons did he give away total?

7) While exercising Oliver did sixty-one push-ups in the morning and eighteen more in the afternoon. How many push-ups did Oliver do total?

8) Dave had $89. Later he sold some of his old toys and got another $10. How much money does he have total?

9) For Halloween Edward got forty-seven ounces of candy and Isabel got twenty-four ounces of candy. What is the combined weight they received?

10) Olivia had sixty-four pieces of candy. Her friend gave her twenty-nine more pieces. How many pieces of candy did Olivia have total?

11) A store sold ninety-seven cold drinks and two hot drinks. How many drinks did they sell total?

12) There were sixty-four people in line at lunch when five more got in line. How many people were there total in line?

Answers

1. _____
2. _____
3. _____
4. _____
5. _____
6. _____
7. _____
8. _____
9. _____
10. _____
11. _____
12. _____

1-10	92	83	75	67	58	50	42	33	25	17
11-12	8	0								

Word Addition and Subtraction (within 100) Name: **Answer Key**

Solve each problem.

1) Henry collected seventy-three cans to recycle on Monday and seven more on Tuesday. How many cans did Henry collect all together? Add To (Result Unknown)

2) A pet store had seventy-three birds that talked and four that didn't. How many birds did the pet store have total? Add To (Result Unknown)

3) Emily received fifty-three text messages before noon and another four after noon. How many text messages did Emily receive total? Add To (Result Unknown)

4) At the zoo Carol took fifty-seven pictures. If her sister took another ten pictures, how many did they take total? Add To (Result Unknown)

5) Gwen spent forty-nine minutes drawing at school and two minutes drawing at home. How many minutes total did she spend drawing? Add To (Result Unknown)

6) A clown gave away twenty-eight balloons to girls and seventeen balloons to boys. How many balloons did he give away total? Add To (Result Unknown)

7) While exercising Oliver did sixty-one push-ups in the morning and eighteen more in the afternoon. How many push-ups did Oliver do total? Add To (Result Unknown)

8) Dave had $89. Later he sold some of his old toys and got another $10. How much money does he have total? Add To (Result Unknown)

9) For Halloween Edward got forty-seven ounces of candy and Isabel got twenty-four ounces of candy. What is the combined weight they received? Add To (Result Unknown)

10) Olivia had sixty-four pieces of candy. Her friend gave her twenty-nine more pieces. How many pieces of candy did Olivia have total? Add To (Result Unknown)

11) A store sold ninety-seven cold drinks and two hot drinks. How many drinks did they sell total? Add To (Result Unknown)

12) There were sixty-four people in line at lunch when five more got in line. How many people were there total in line? Add To (Result Unknown)

Answers

1. **80**
2. **77**
3. **57**
4. **67**
5. **51**
6. **45**
7. **79**
8. **99**
9. **71**
10. **93**
11. **99**
12. **69**

1-10	92	83	75	67	58	50	42	33	25	17
11-12	8	0								

Word Addition and Subtraction (within 100) Name:

Solve each problem.

67	77	79	93	99
45	80	71	57	51

1) Henry collected seventy-three cans to recycle on Monday and seven more on Tuesday. How many cans did Henry collect all together?

2) A pet store had seventy-three birds that talked and four that didn't. How many birds did the pet store have total?

3) Emily received fifty-three text messages before noon and another four after noon. How many text messages did Emily receive total?

4) At the zoo Carol took fifty-seven pictures. If her sister took another ten pictures, how many did they take total?

5) Gwen spent forty-nine minutes drawing at school and two minutes drawing at home. How many minutes total did she spend drawing?

6) A clown gave away twenty-eight balloons to girls and seventeen balloons to boys. How many balloons did he give away total?

7) While exercising Oliver did sixty-one push-ups in the morning and eighteen more in the afternoon. How many push-ups did Oliver do total?

8) Dave had $89. Later he sold some of his old toys and got another $10. How much money does he have total?

9) For Halloween Edward got forty-seven ounces of candy and Isabel got twenty-four ounces of candy. What is the combined weight they received?

10) Olivia had sixty-four pieces of candy. Her friend gave her twenty-nine more pieces. How many pieces of candy did Olivia have total?

Answers

1. _____
2. _____
3. _____
4. _____
5. _____
6. _____
7. _____
8. _____
9. _____
10. _____

1-10	90	80	70	60	50	40	30	20	10	0

Word Addition and Subtraction (within 100)

Name:

Solve each problem.

1) For Halloween Henry got fifty-six ounces of candy and Janet got twenty-seven ounces of candy. What is the combined weight they received?

2) A store has thirty-two shirts. Later they got in eleven more shirts. How many shirts does the store have now?

3) In the first half of a trivia game Mike scored twenty-nine points. In the second half he scored fourteen points. How many points did he score total?

4) There were forty-nine people in line at lunch when eight more got in line. How many people were there total in line?

5) A store sold fifty-five cold drinks and two hot drinks. How many drinks did they sell total?

6) Will had $53. Later he sold some of his old toys and got another $32. How much money does he have total?

7) Oliver had ninety-seven books. During the book fair he bought two more. How many books did Oliver have total?

8) Faye had ninety-nine sheets of paper in her desk and one more in her backpack. How many did she have total?

9) At the fair Isabel started with fifty-two tickets and then bought thirty-eight more. How many tickets did Isabel have total?

10) Olivia spent seventy-two minutes drawing at school and sixteen minutes drawing at home. How many minutes total did she spend drawing?

11) Maria went to the movies fifty-eight times last year and three times this year. How many times did Maria go to the movies total?

12) A pet store had fifty-five birds that talked and seven that didn't. How many birds did the pet store have total?

Answers

1. _____
2. _____
3. _____
4. _____
5. _____
6. _____
7. _____
8. _____
9. _____
10. _____
11. _____
12. _____

1-10	92	83	75	67	58	50	42	33	25	17
11-12	8	0								

Word Addition and Subtraction (within 100) Name: **Answer Key**

Solve each problem.

1) For Halloween Henry got fifty-six ounces of candy and Janet got twenty-seven ounces of candy. What is the combined weight they received? — Add To (Result Unknown)

2) A store has thirty-two shirts. Later they got in eleven more shirts. How many shirts does the store have now? — Add To (Result Unknown)

3) In the first half of a trivia game Mike scored twenty-nine points. In the second half he scored fourteen points. How many points did he score total? — Add To (Result Unknown)

4) There were forty-nine people in line at lunch when eight more got in line. How many people were there total in line? — Add To (Result Unknown)

5) A store sold fifty-five cold drinks and two hot drinks. How many drinks did they sell total? — Add To (Result Unknown)

6) Will had $53. Later he sold some of his old toys and got another $32. How much money does he have total? — Add To (Result Unknown)

7) Oliver had ninety-seven books. During the book fair he bought two more. How many books did Oliver have total? — Add To (Result Unknown)

8) Faye had ninety-nine sheets of paper in her desk and one more in her backpack. How many did she have total? — Add To (Result Unknown)

9) At the fair Isabel started with fifty-two tickets and then bought thirty-eight more. How many tickets did Isabel have total? — Add To (Result Unknown)

10) Olivia spent seventy-two minutes drawing at school and sixteen minutes drawing at home. How many minutes total did she spend drawing? — Add To (Result Unknown)

11) Maria went to the movies fifty-eight times last year and three times this year. How many times did Maria go to the movies total? — Add To (Result Unknown)

12) A pet store had fifty-five birds that talked and seven that didn't. How many birds did the pet store have total? — Add To (Result Unknown)

Answers

1. 83
2. 43
3. 43
4. 57
5. 57
6. 85
7. 99
8. 100
9. 90
10. 88
11. 61
12. 62

1-10	92	83	75	67	58	50	42	33	25	17
11-12	8	0								

Word Addition and Subtraction (within 100)

Name:

Solve each problem.

57	85	43	43	57
83	88	99	100	90

1) For Halloween Henry got fifty-six ounces of candy and Janet got twenty-seven ounces of candy. What is the combined weight they received?

2) A store has thirty-two shirts. Later they got in eleven more shirts. How many shirts does the store have now?

3) In the first half of a trivia game Mike scored twenty-nine points. In the second half he scored fourteen points. How many points did he score total?

4) There were forty-nine people in line at lunch when eight more got in line. How many people were there total in line?

5) A store sold fifty-five cold drinks and two hot drinks. How many drinks did they sell total?

6) Will had $53. Later he sold some of his old toys and got another $32. How much money does he have total?

7) Oliver had ninety-seven books. During the book fair he bought two more. How many books did Oliver have total?

8) Faye had ninety-nine sheets of paper in her desk and one more in her backpack. How many did she have total?

9) At the fair Isabel started with fifty-two tickets and then bought thirty-eight more. How many tickets did Isabel have total?

10) Olivia spent seventy-two minutes drawing at school and sixteen minutes drawing at home. How many minutes total did she spend drawing?

Answers

1. _____
2. _____
3. _____
4. _____
5. _____
6. _____
7. _____
8. _____
9. _____
10. _____

1-10	90	80	70	60	50	40	30	20	10	0